Domino Knights

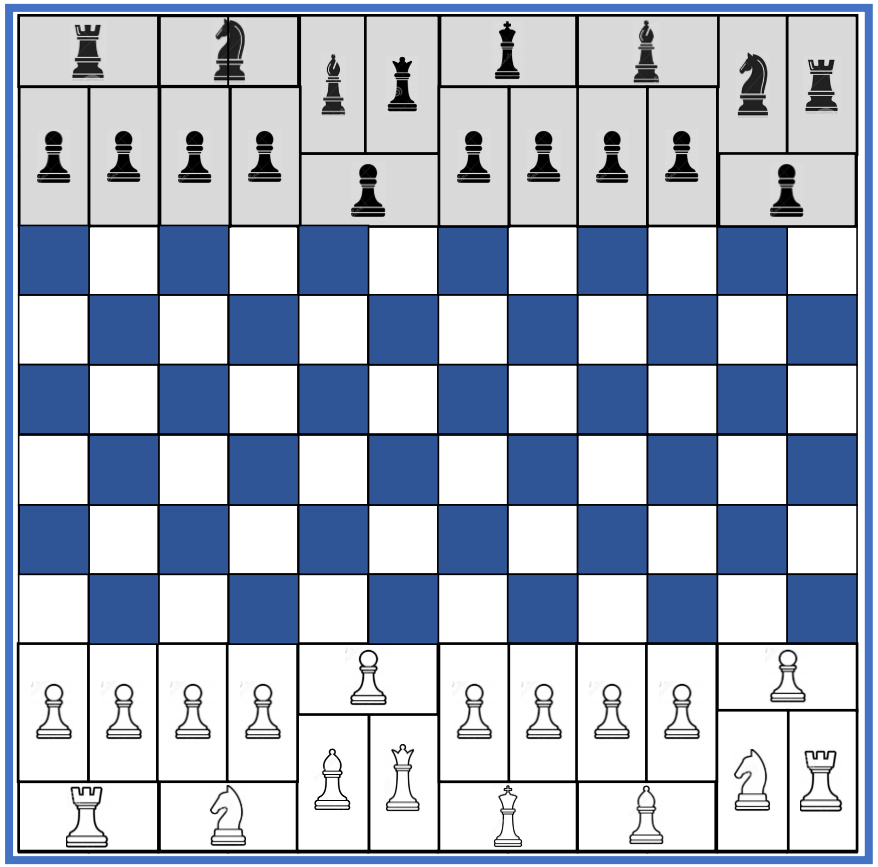

If chess pieces were domino sized….

… how would the knight move?

Domino Knights

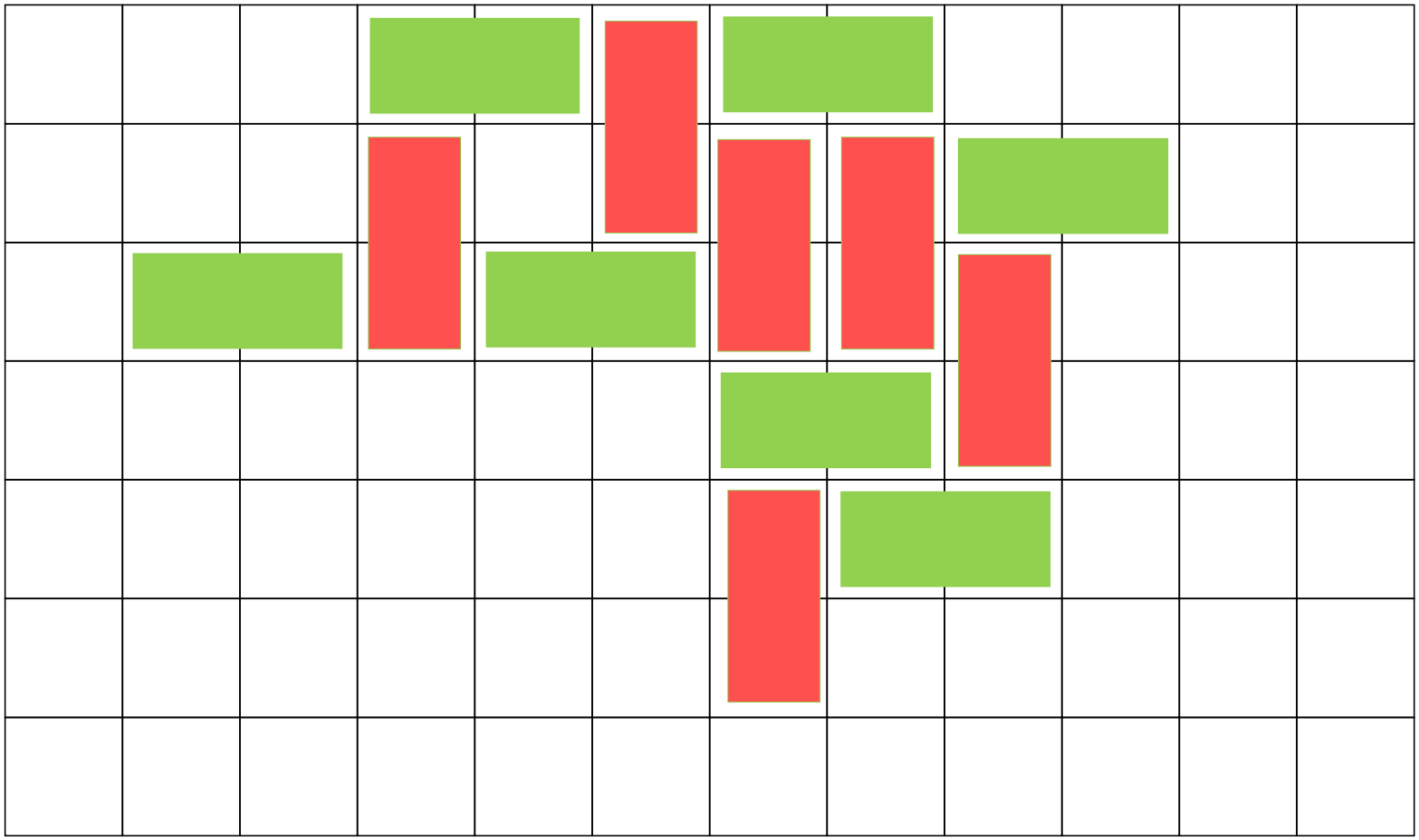

Domino Knights

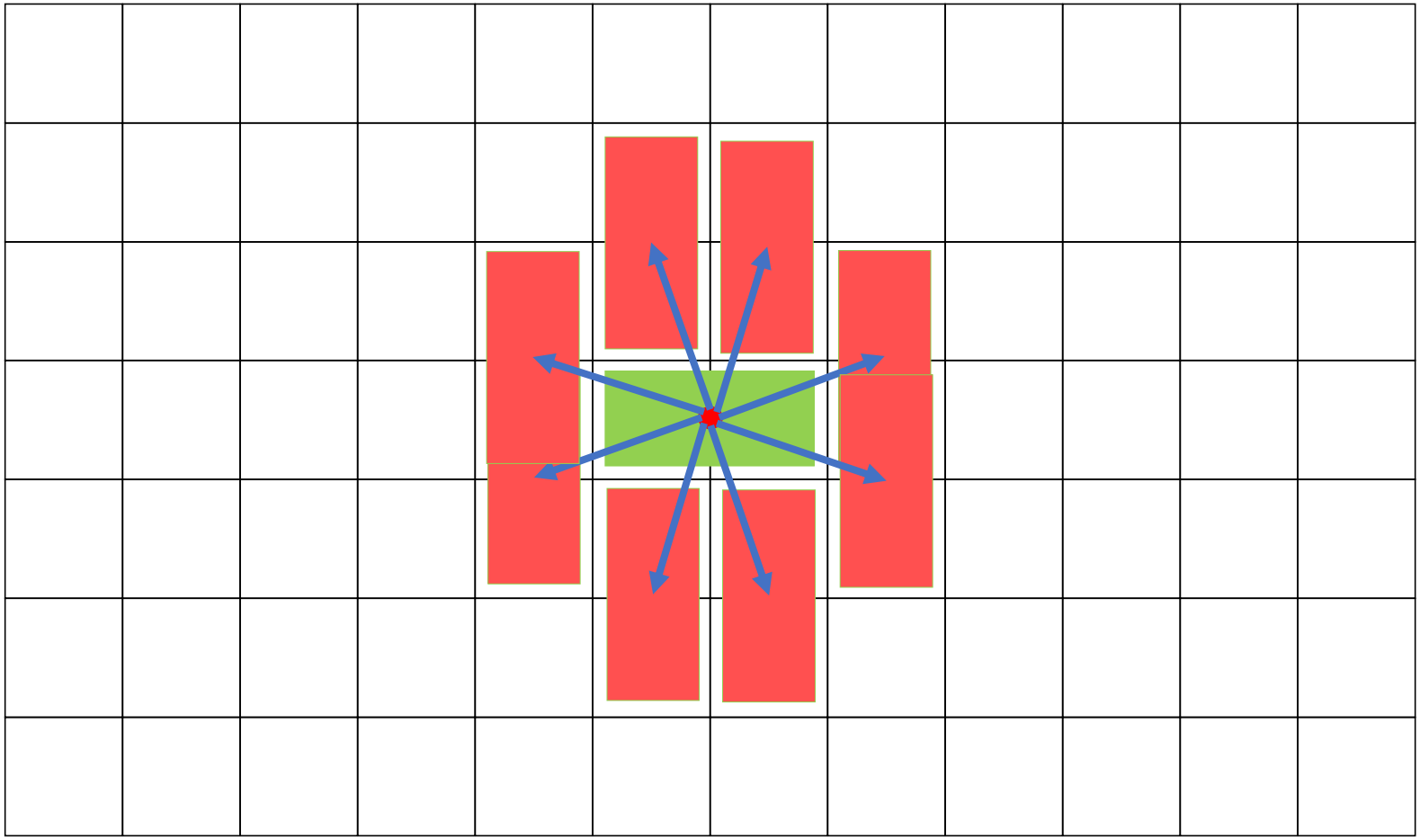

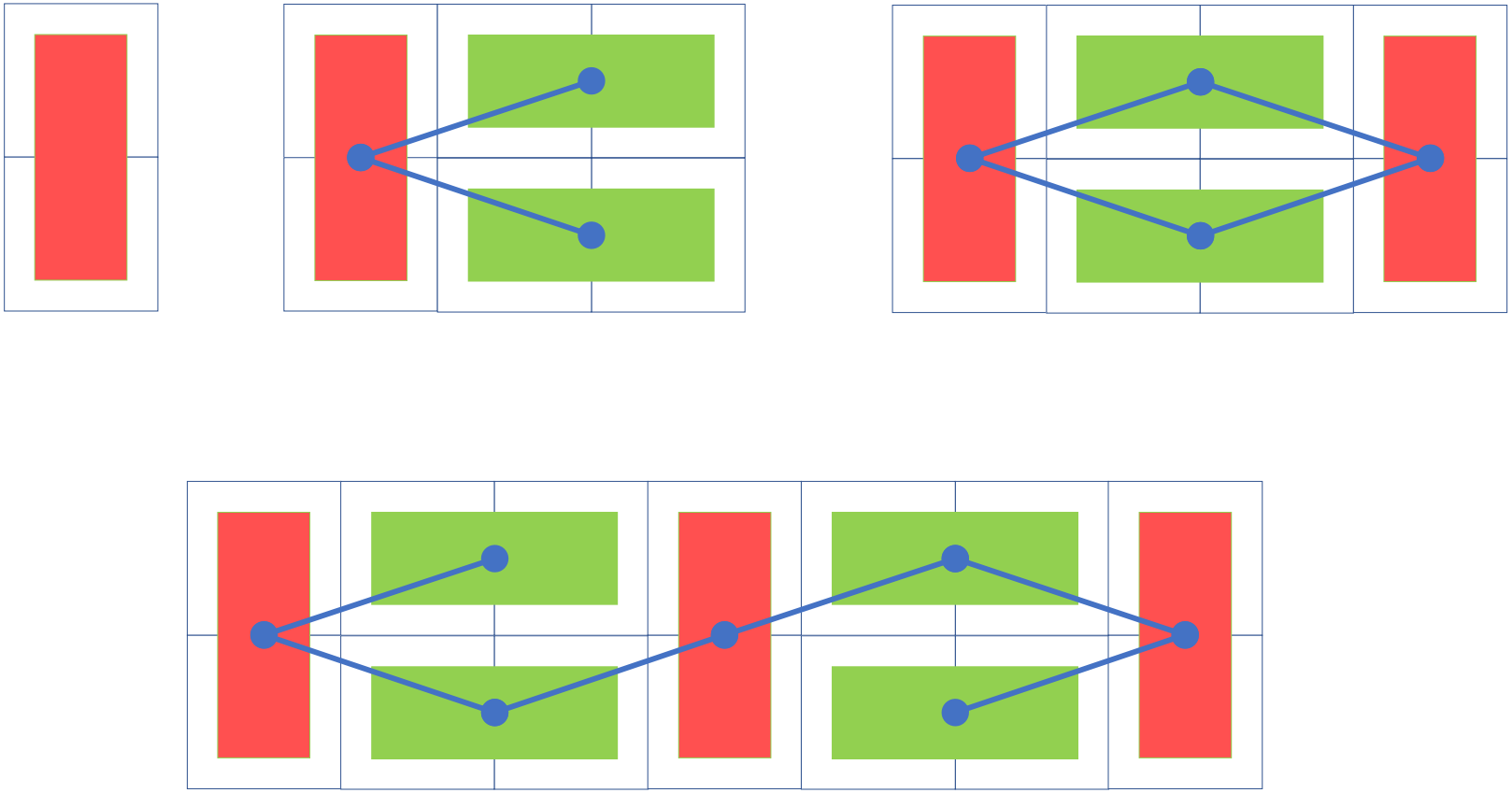

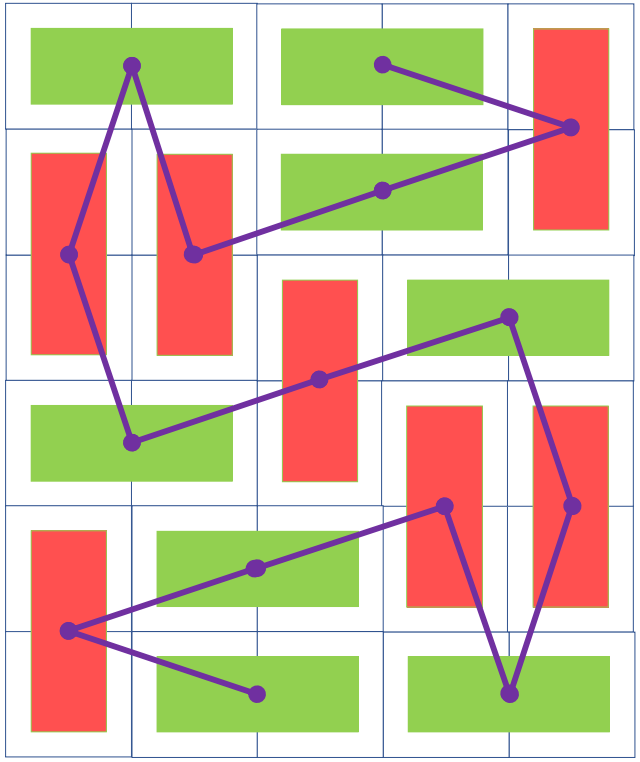

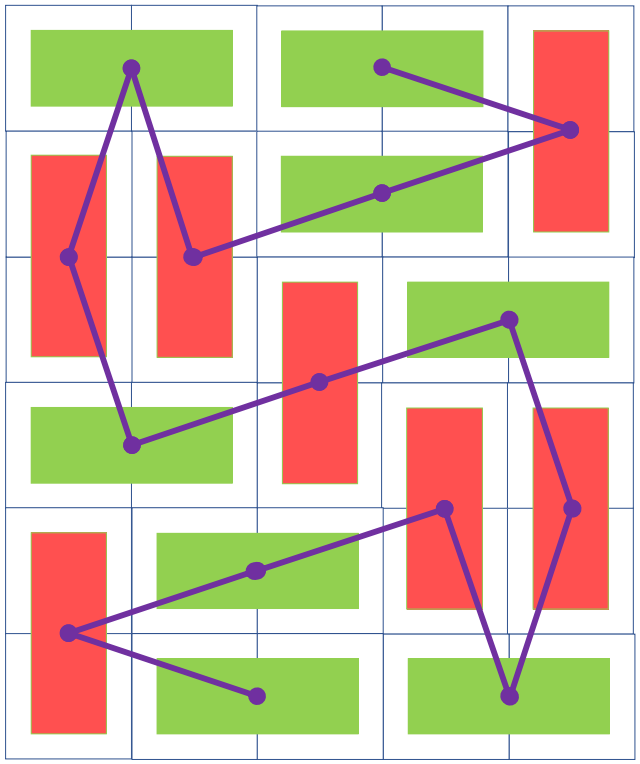

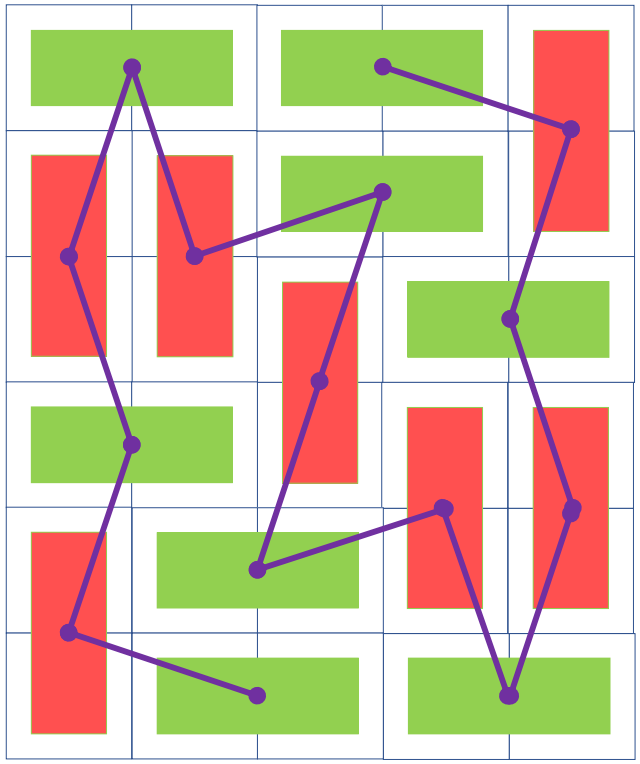

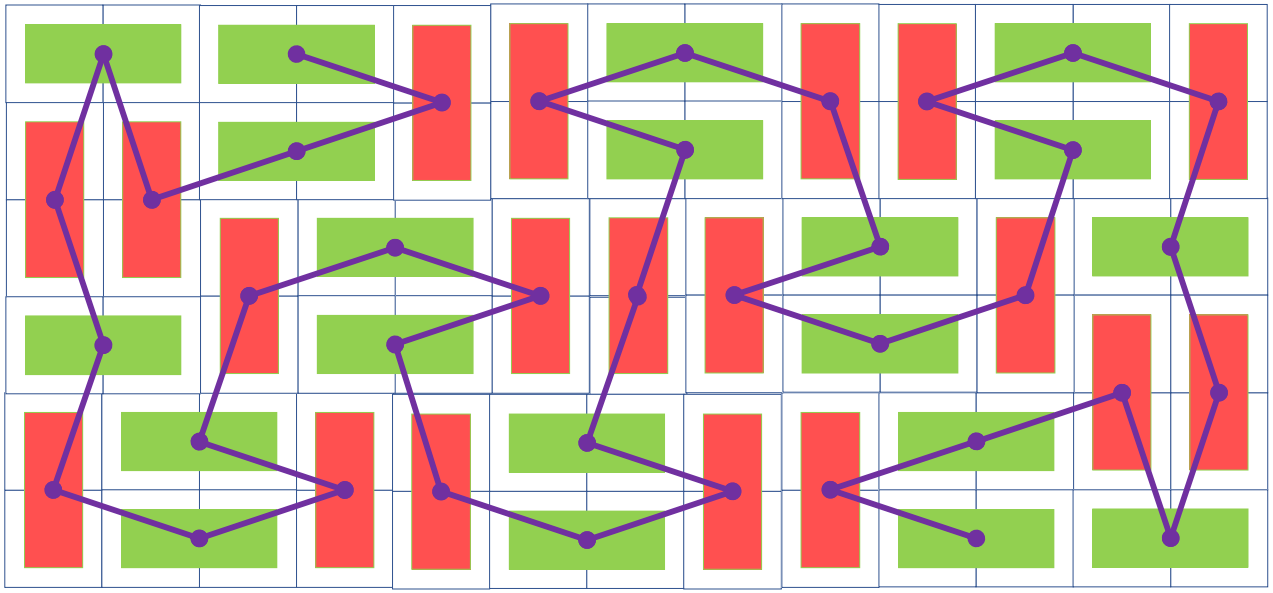

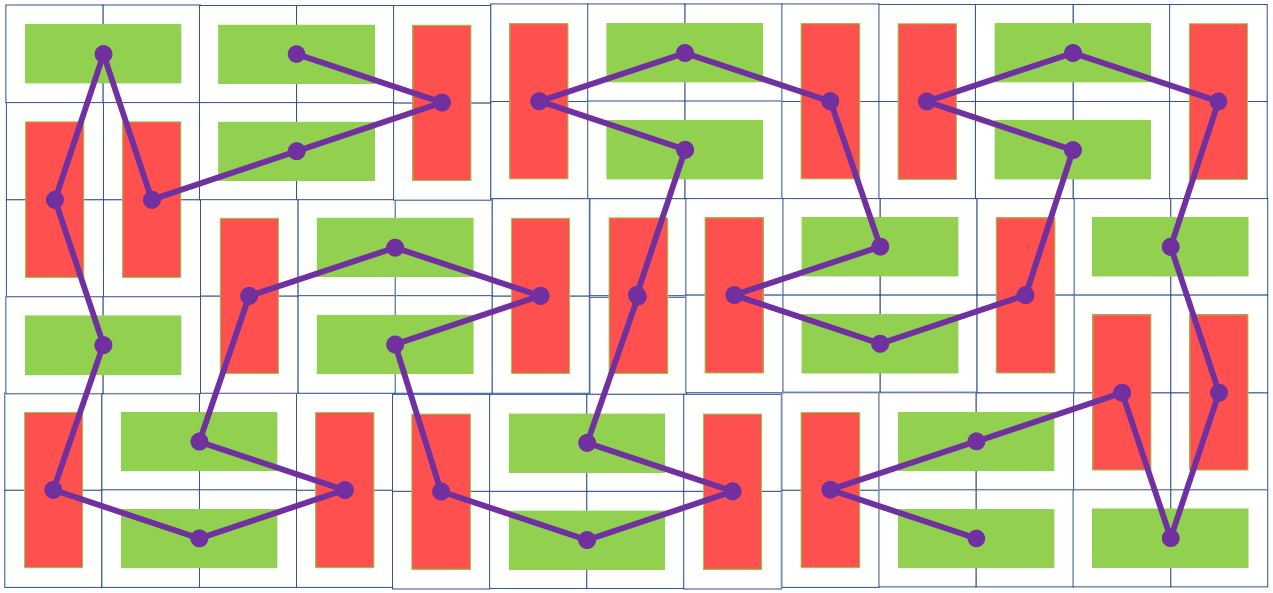

A	B
C	D

A	B	A	B	A	B	A	B	A	B
C	D	C	D	C	D	C	D	C	D
A	B	A	B	A	B	A	B	A	B
C	D	C	D	C	D	C	D	C	D
A	B	A	B	A	B	A	B	A	B
C	D	C	D	C	D	C	D	C	D
A	B	A	B	A	B	A	B	A	B
C	D	C	D	C	D	C	D	C	D
A	B	A	B	A	B	A	B	A	B
C	D	C	D	C	D	C	D	C	D

A	B
C	D

A + B > C + D

A	B	A	B	A	B	A	B	A	B
C	D	C	D	C	D	C	D	C	D
A	B	A	B	A	B	A	B	A	B
C	D	C	D	C	D	C	D	C	D
A	B	A	B	A	B	A	B	A	B
C	D	C	D	C	D	C	D	C	D
A	B	A	B	A	B	A	B	A	B
C	D	C	D	C	D	C	D	C	D
A	B	A	B	A	B	A	B	A	B
C	D	C	D	C	D	C	D	C	D

A	B
C	D

$A + B > C + D$

$A + C > B + D$

$2A + B + C$
$> B + C + 2D$

$\Rightarrow A > D$

A	B	A	B	A	B	A	B	A	B
C	D	C	D	C	D	C	D	C	D
A	B	A	B	A	B	A	B	A	B
C	D	C	D	C	D	C	D	C	D
A	B	A	B	A	B	A	B	A	B
C	D	C	D	C	D	C	D	C	D
A	B	A	B	A	B	A	B	A	B
C	D	C	D	C	D	C	D	C	D
A	B	A	B	A	B	A	B	A	B
C	D	C	D	C	D	C	D	C	D

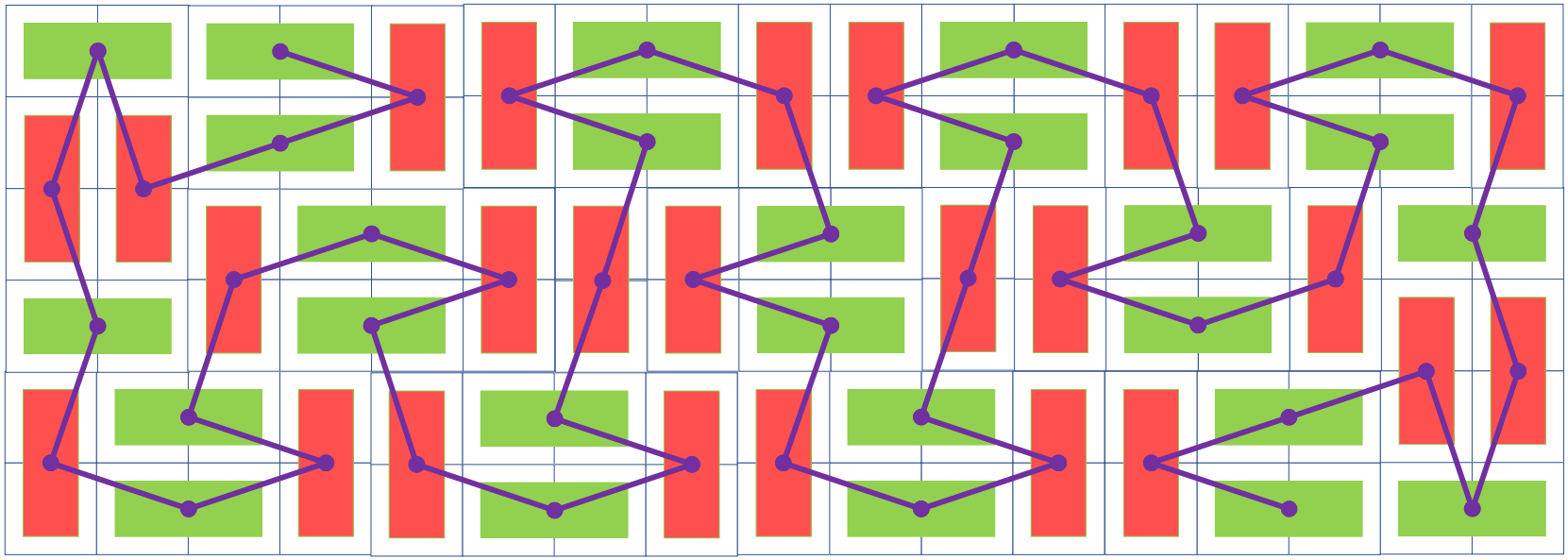

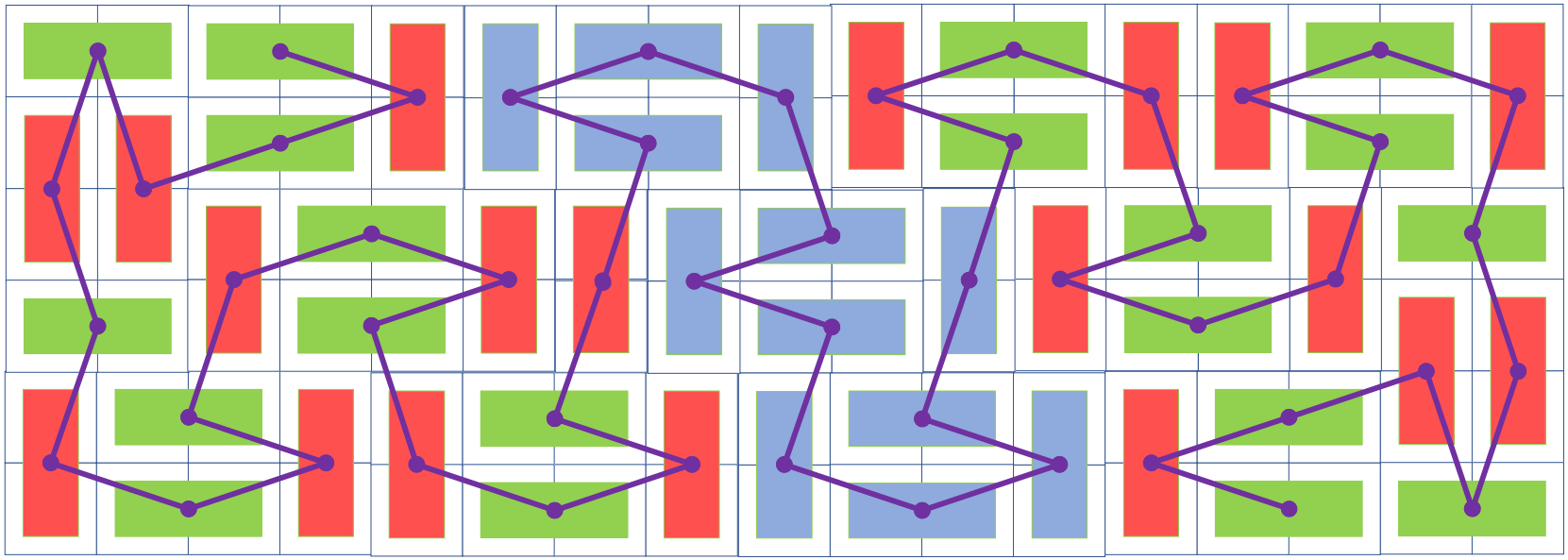

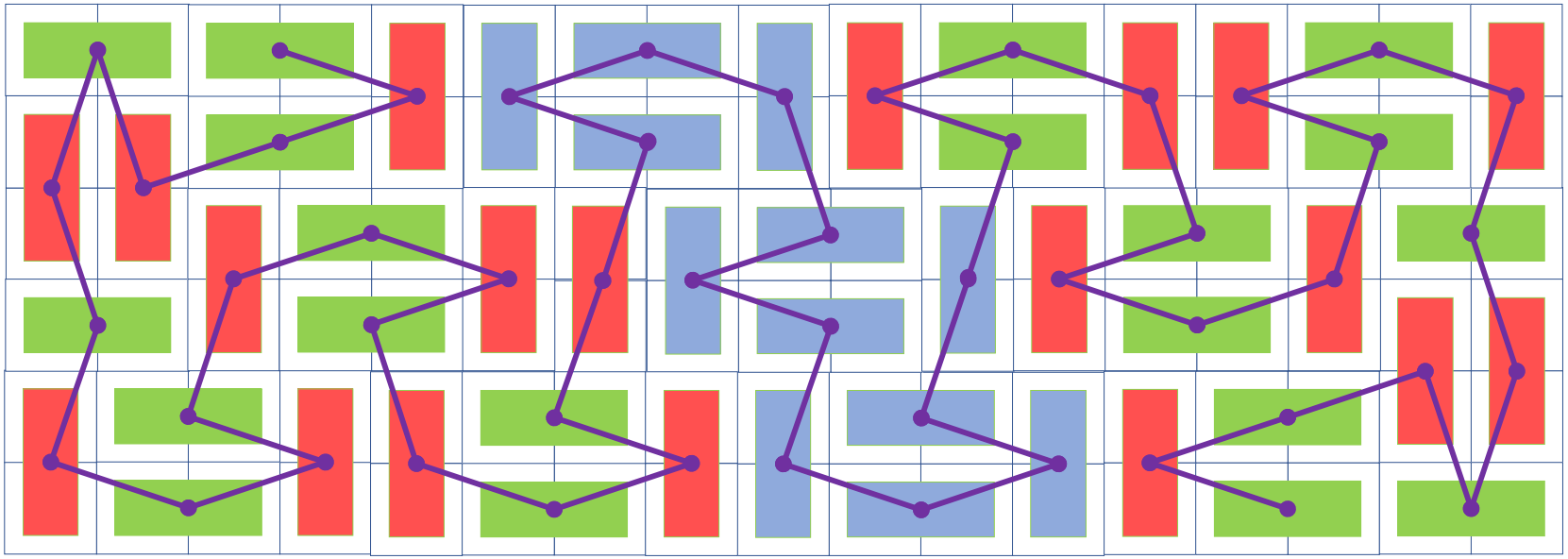

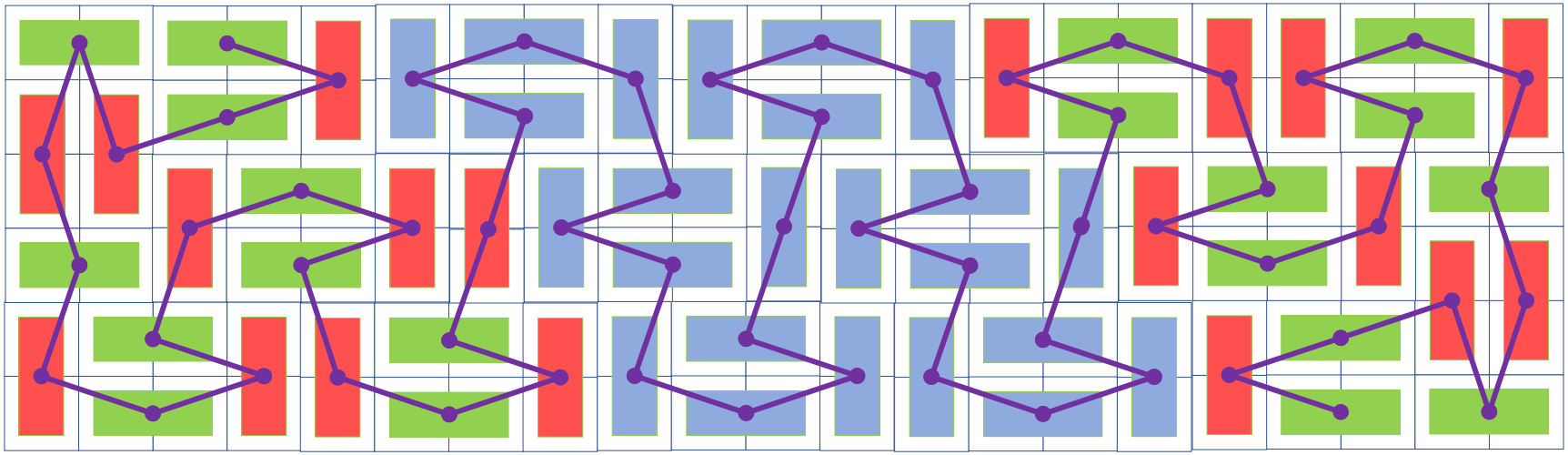

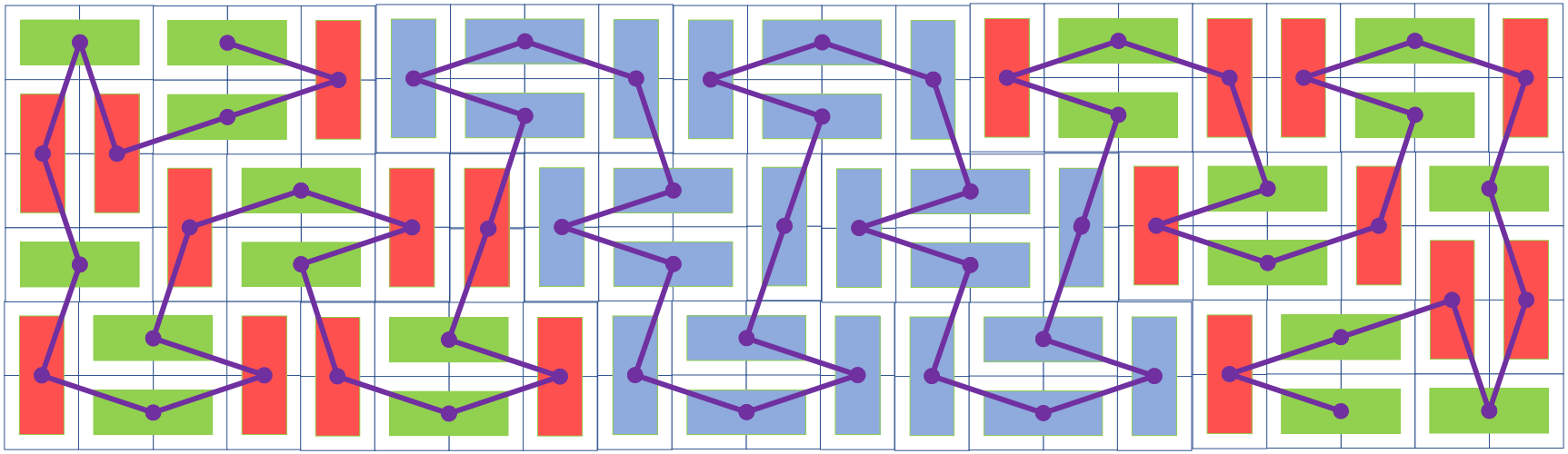

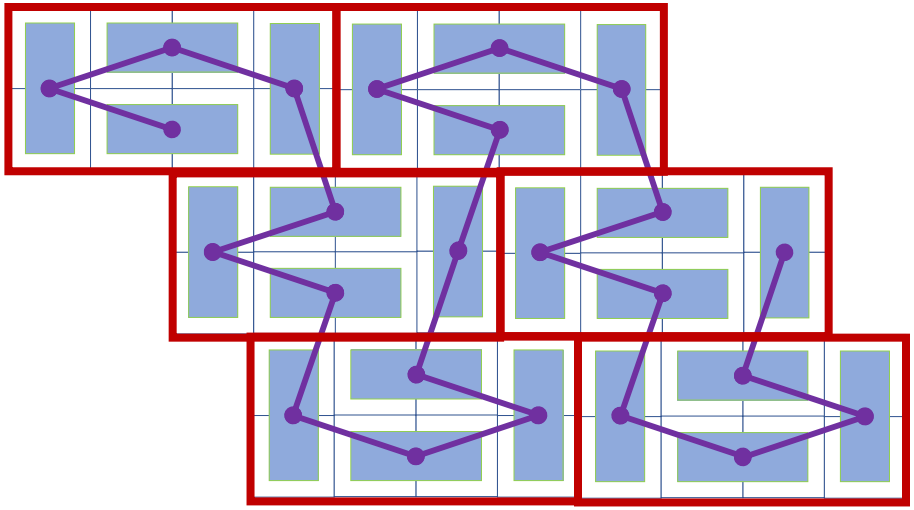

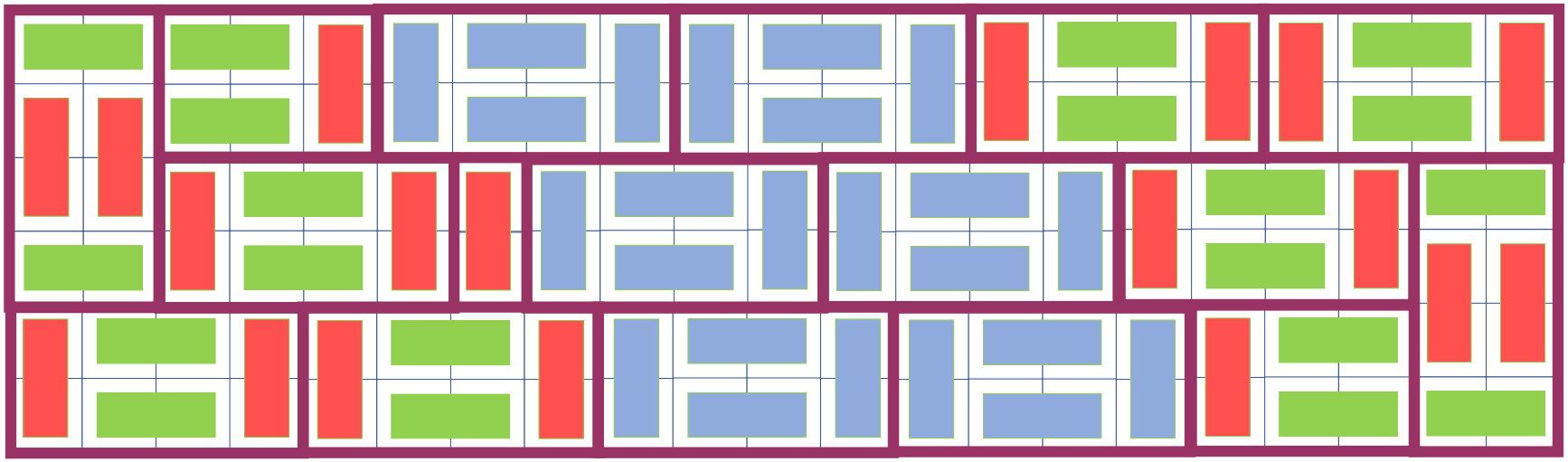

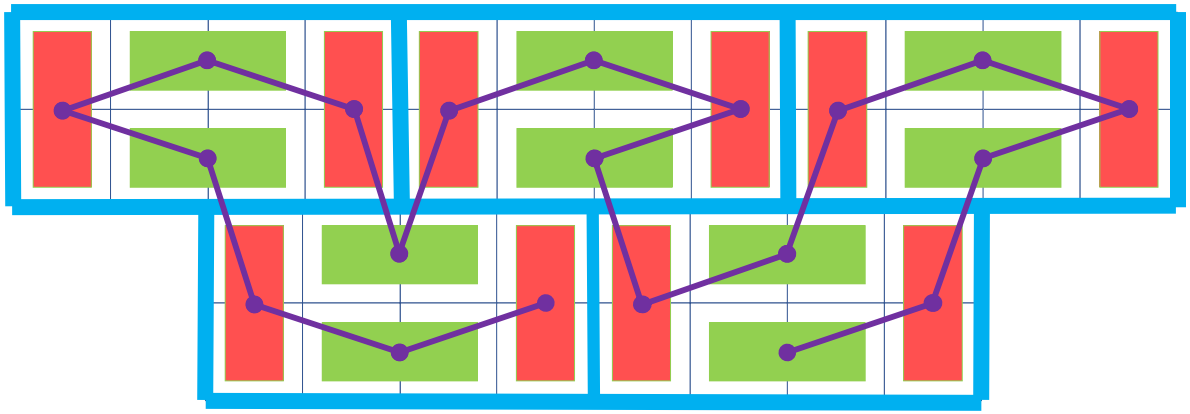

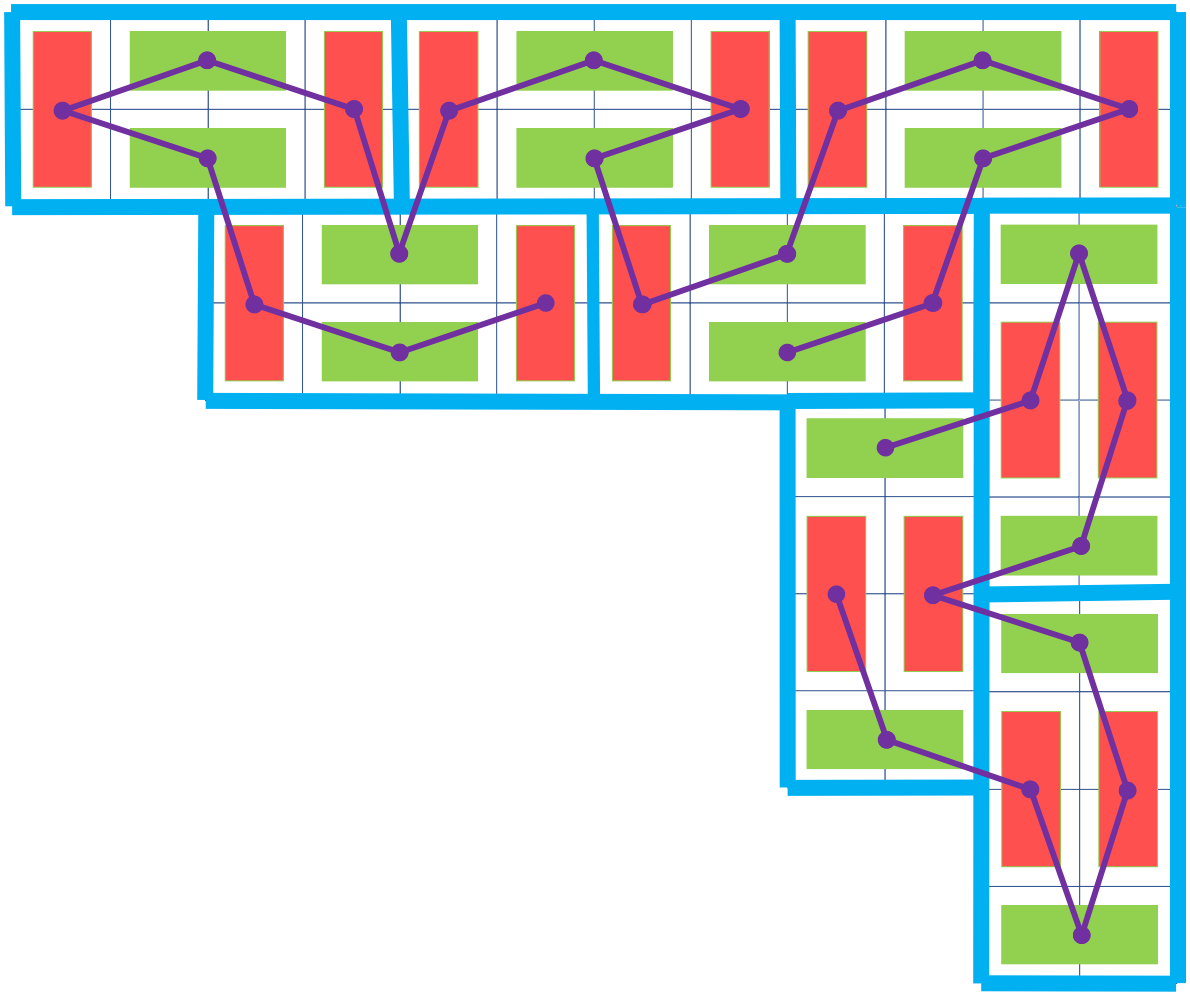

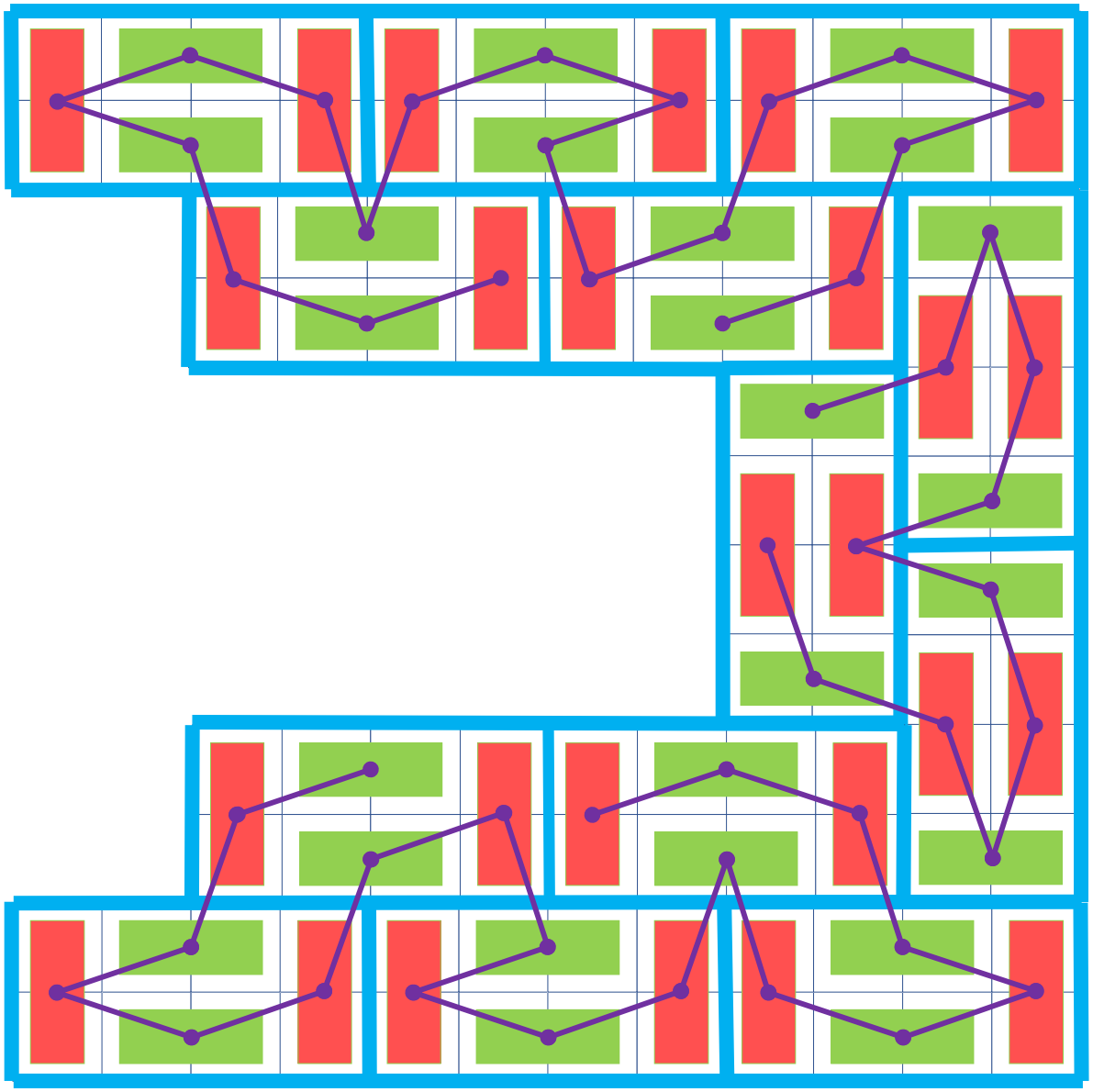

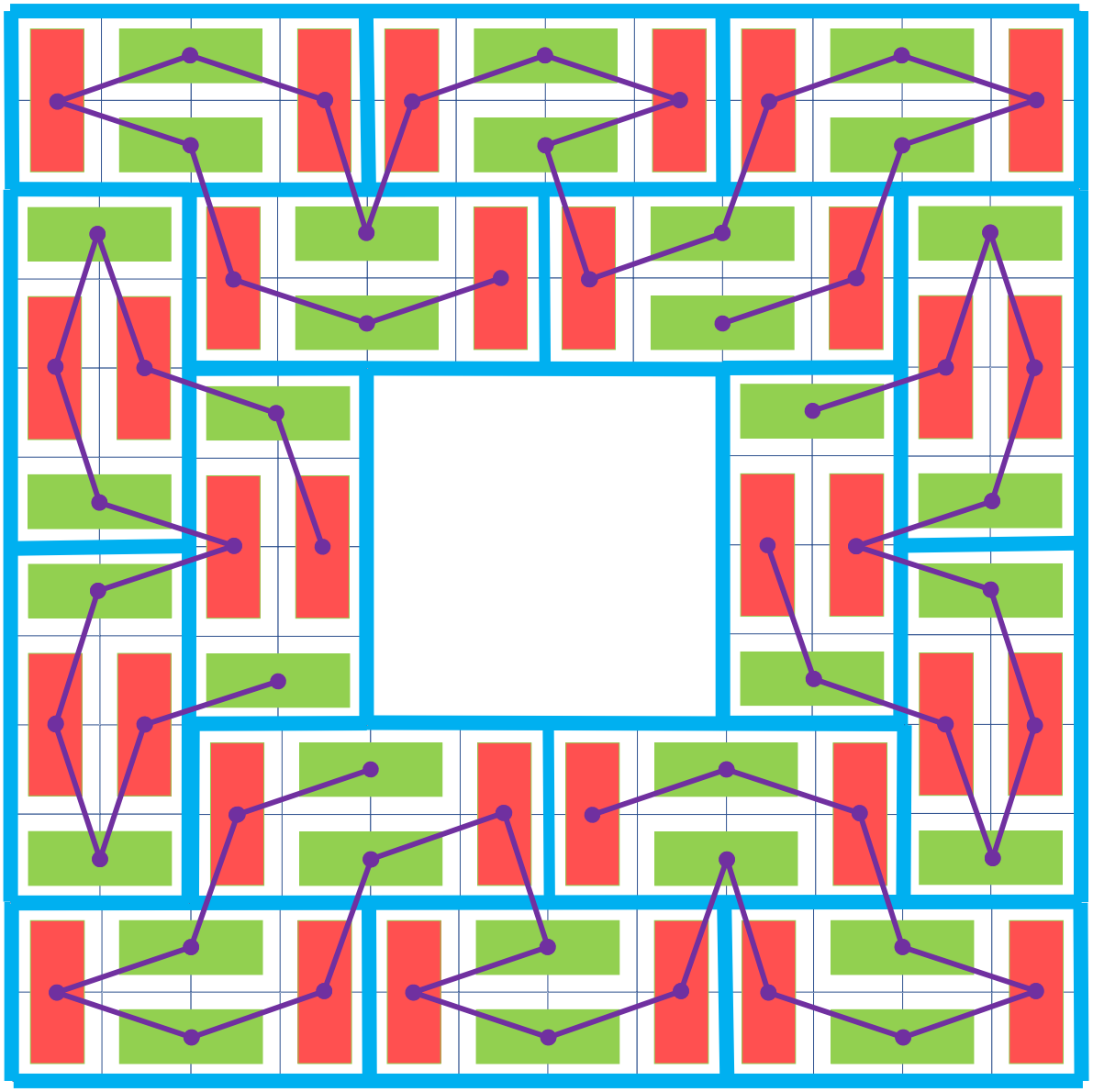

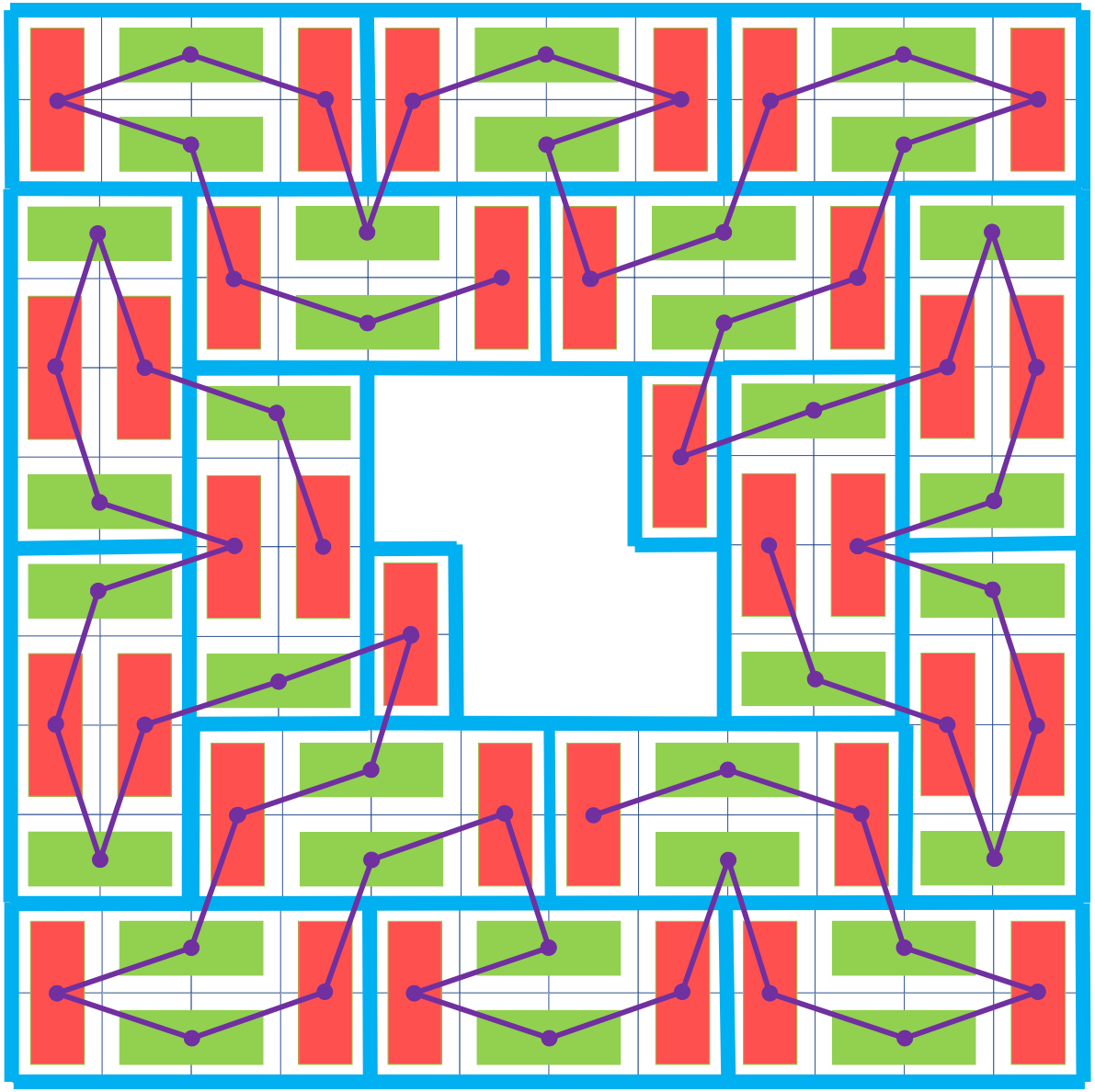

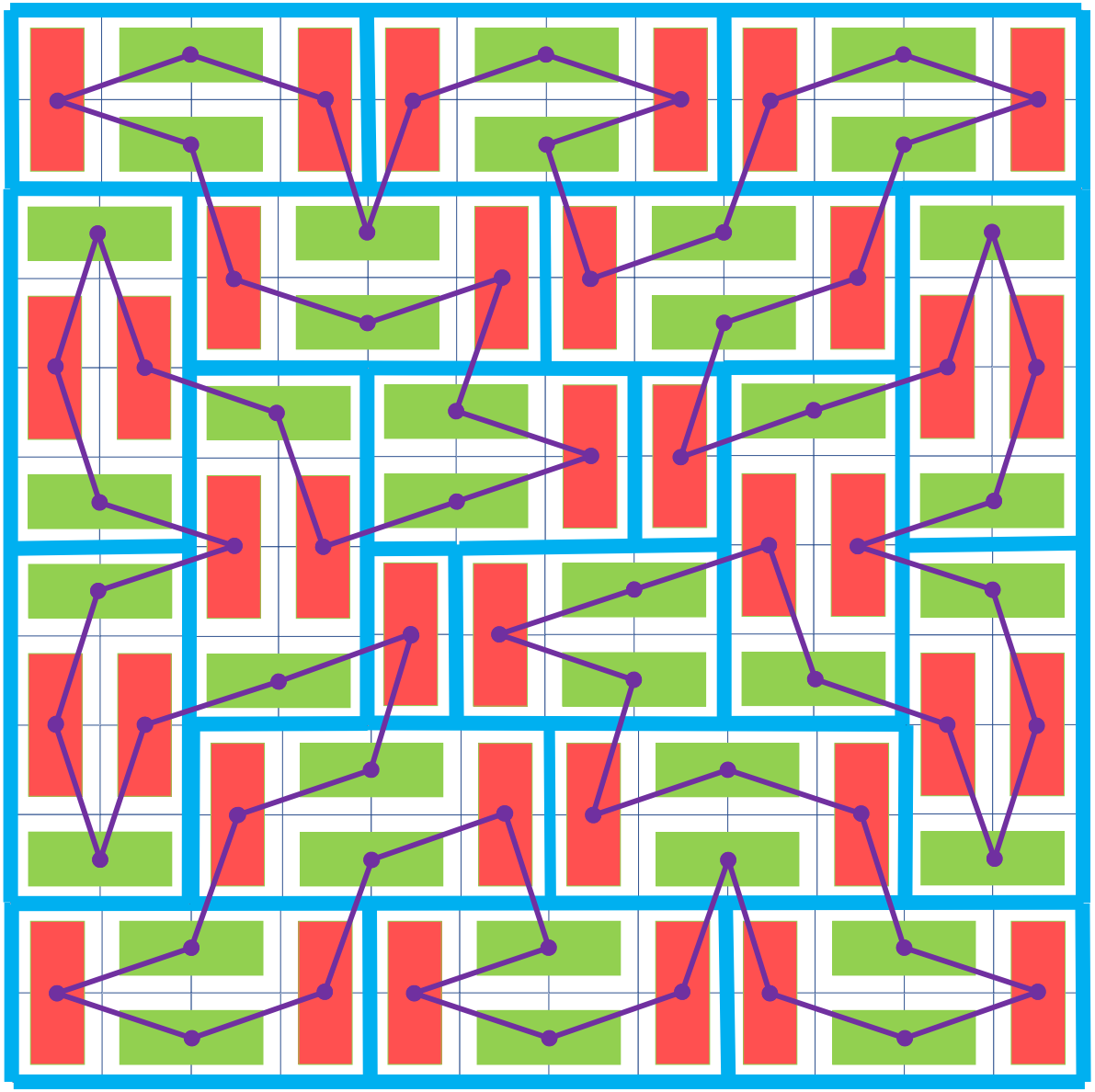

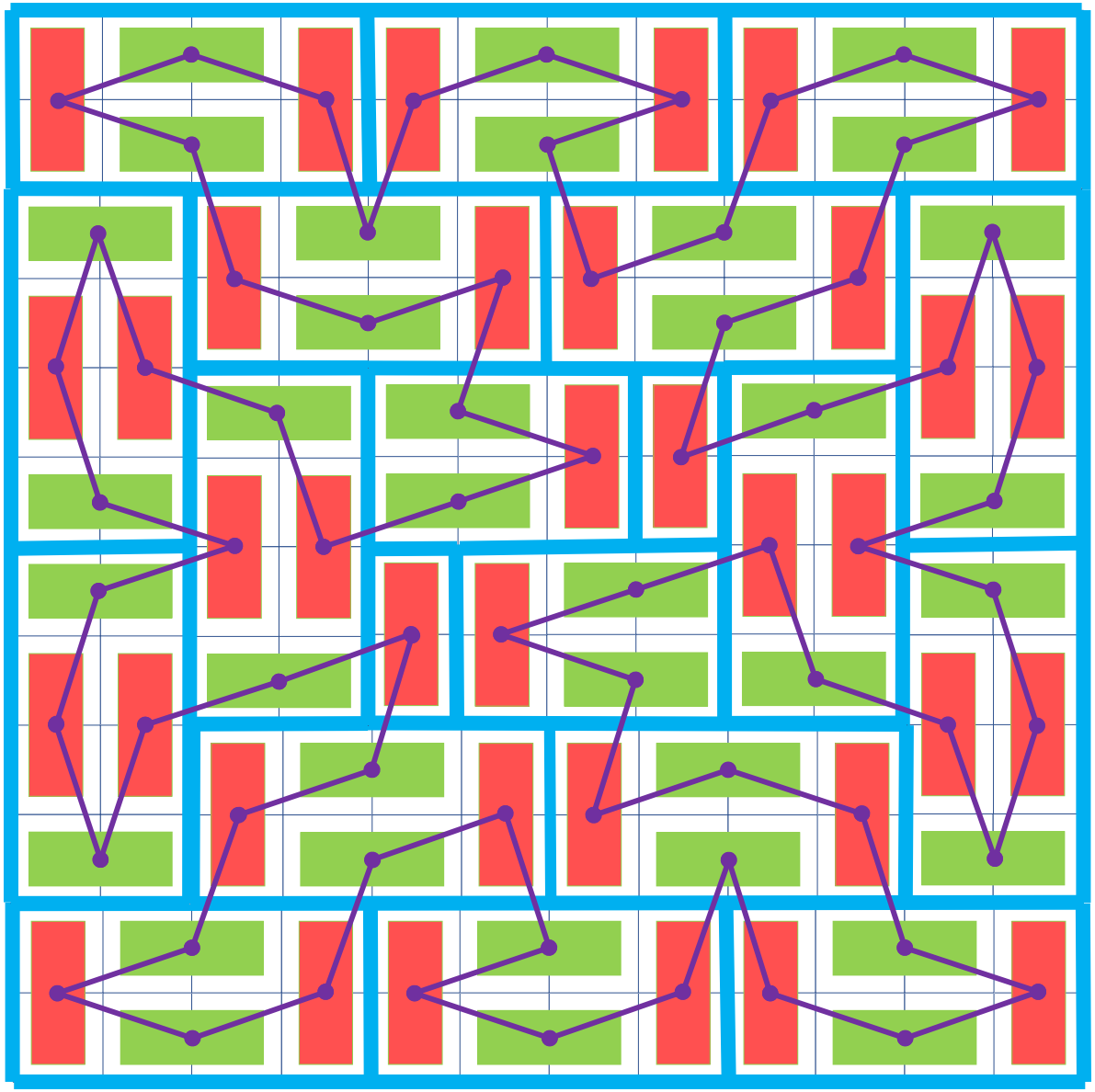

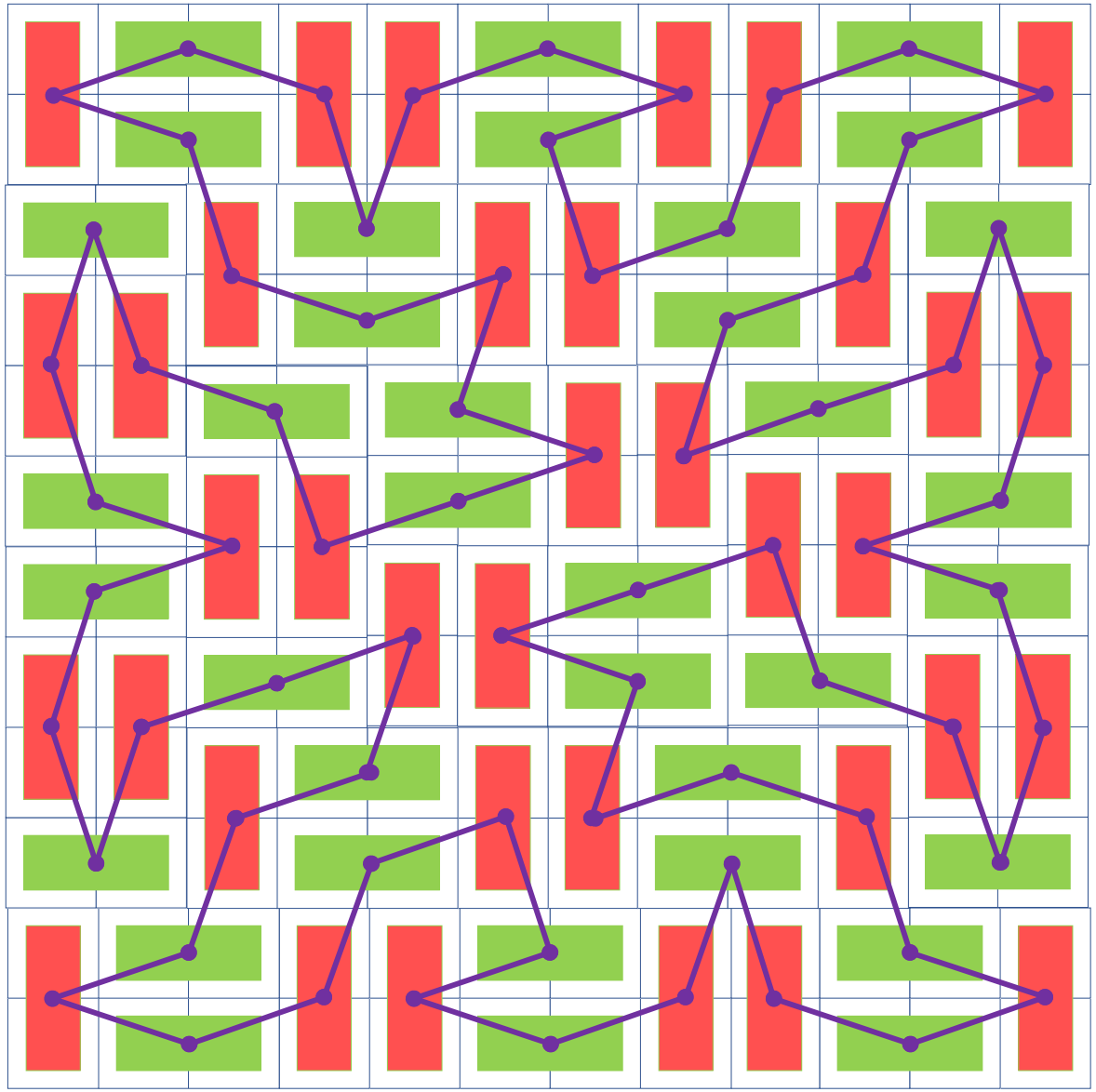

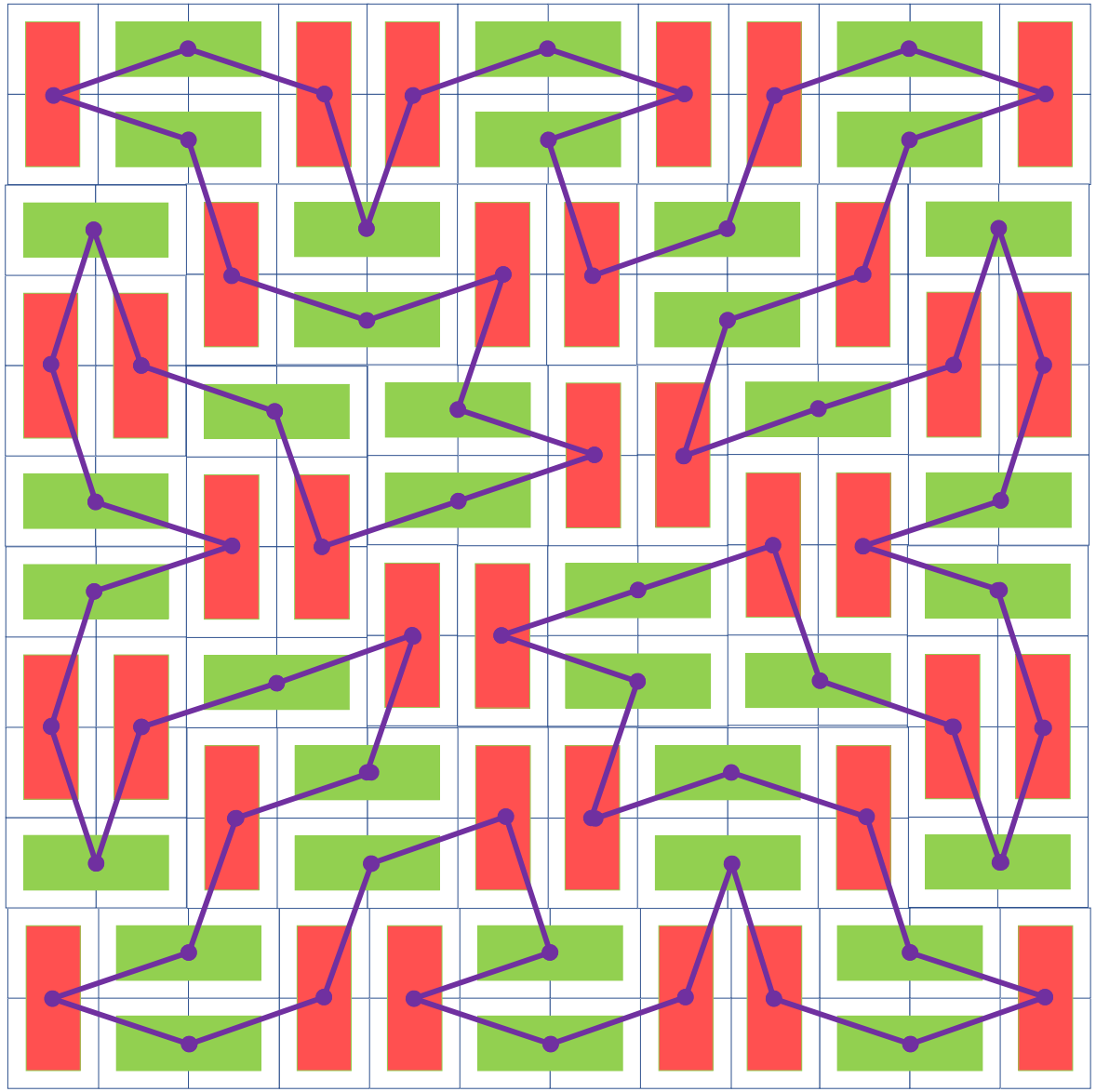

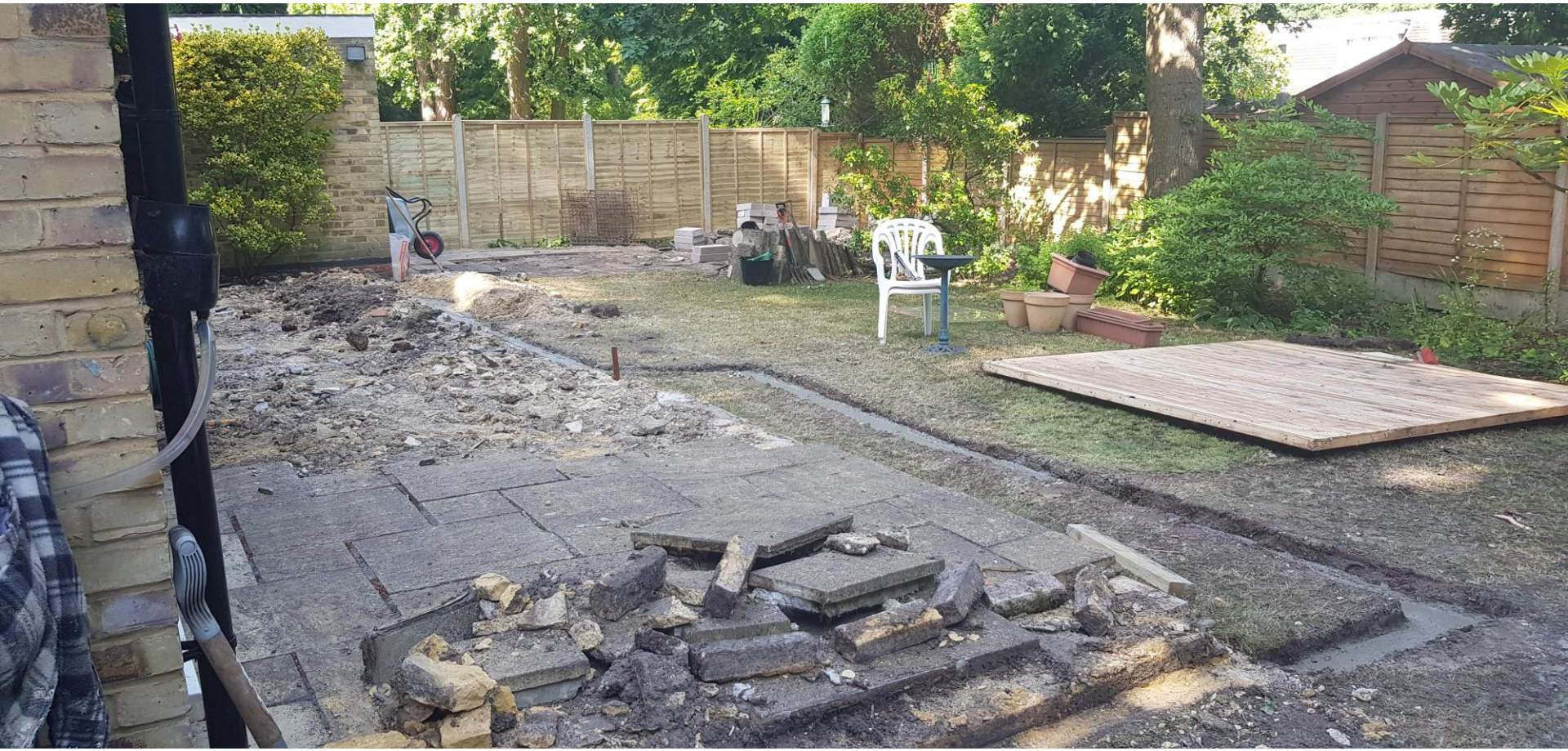

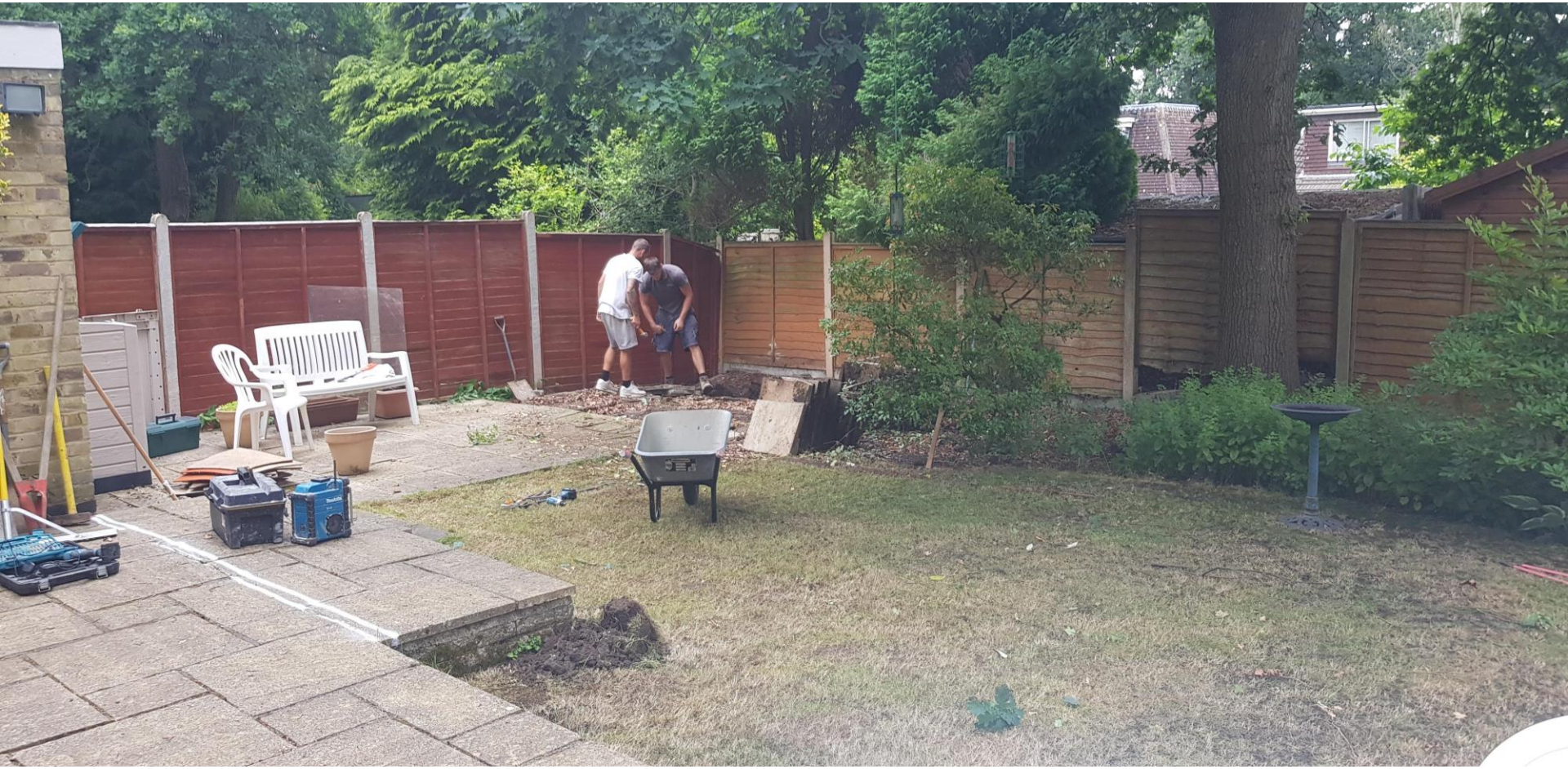

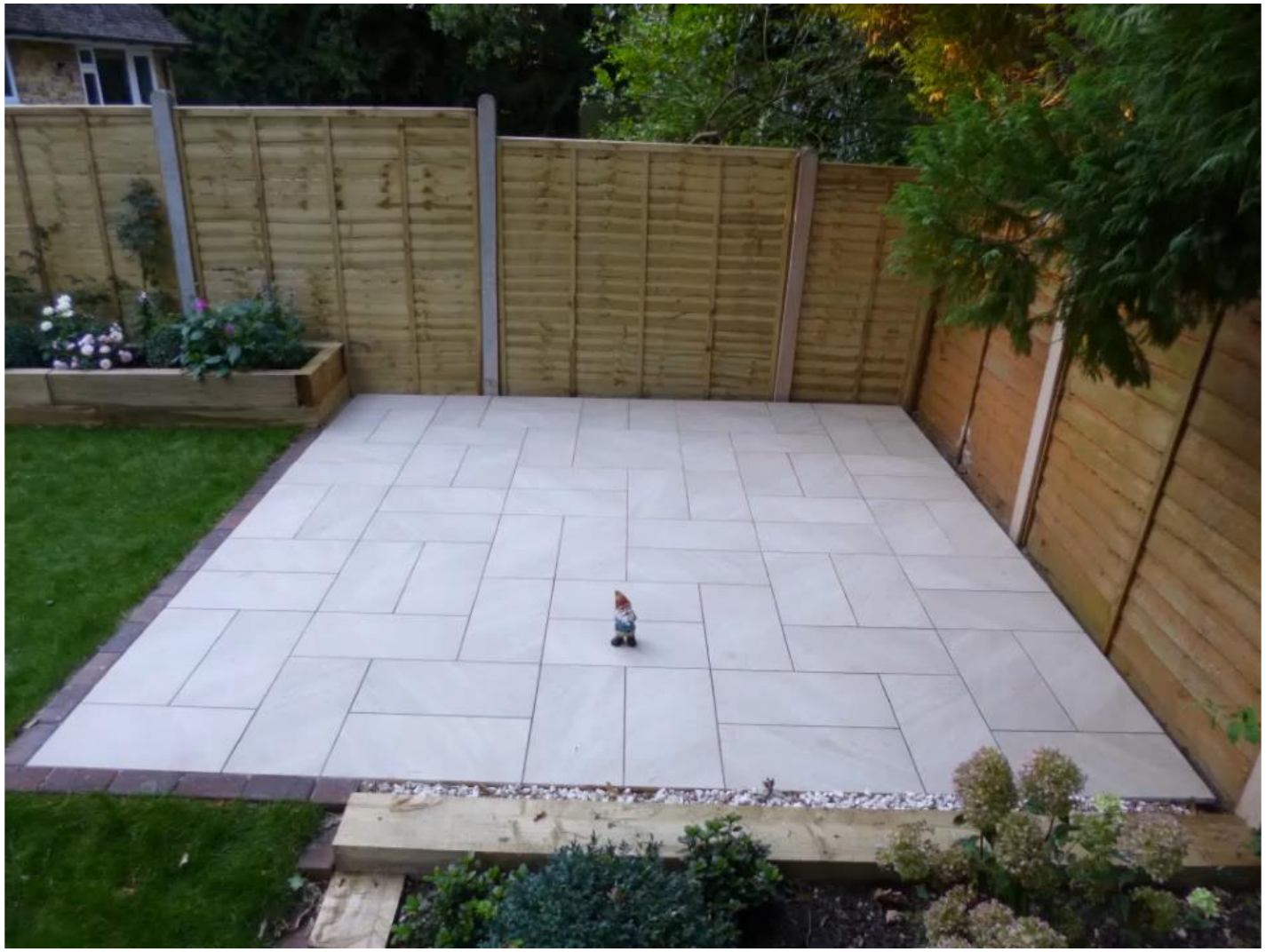

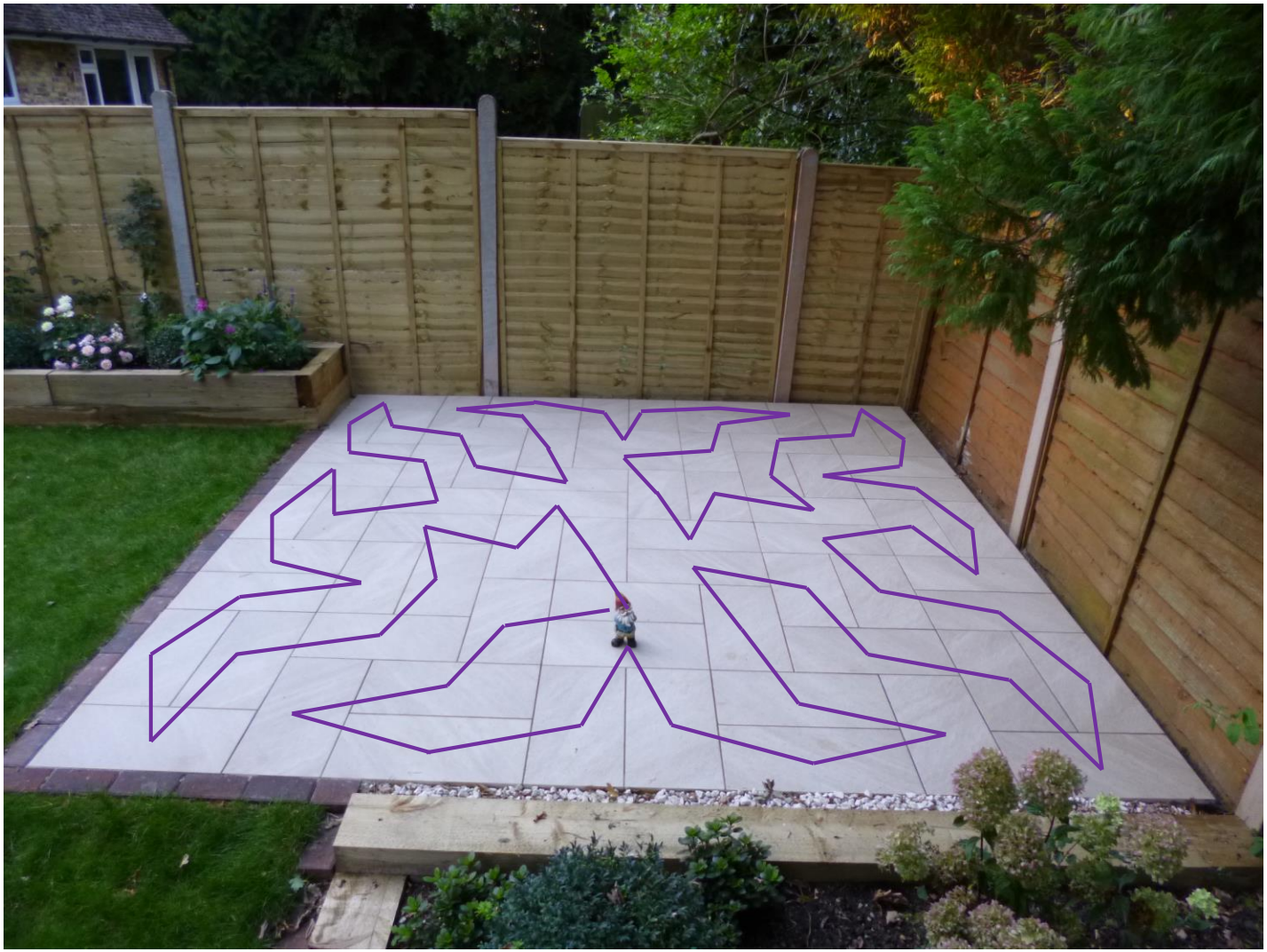

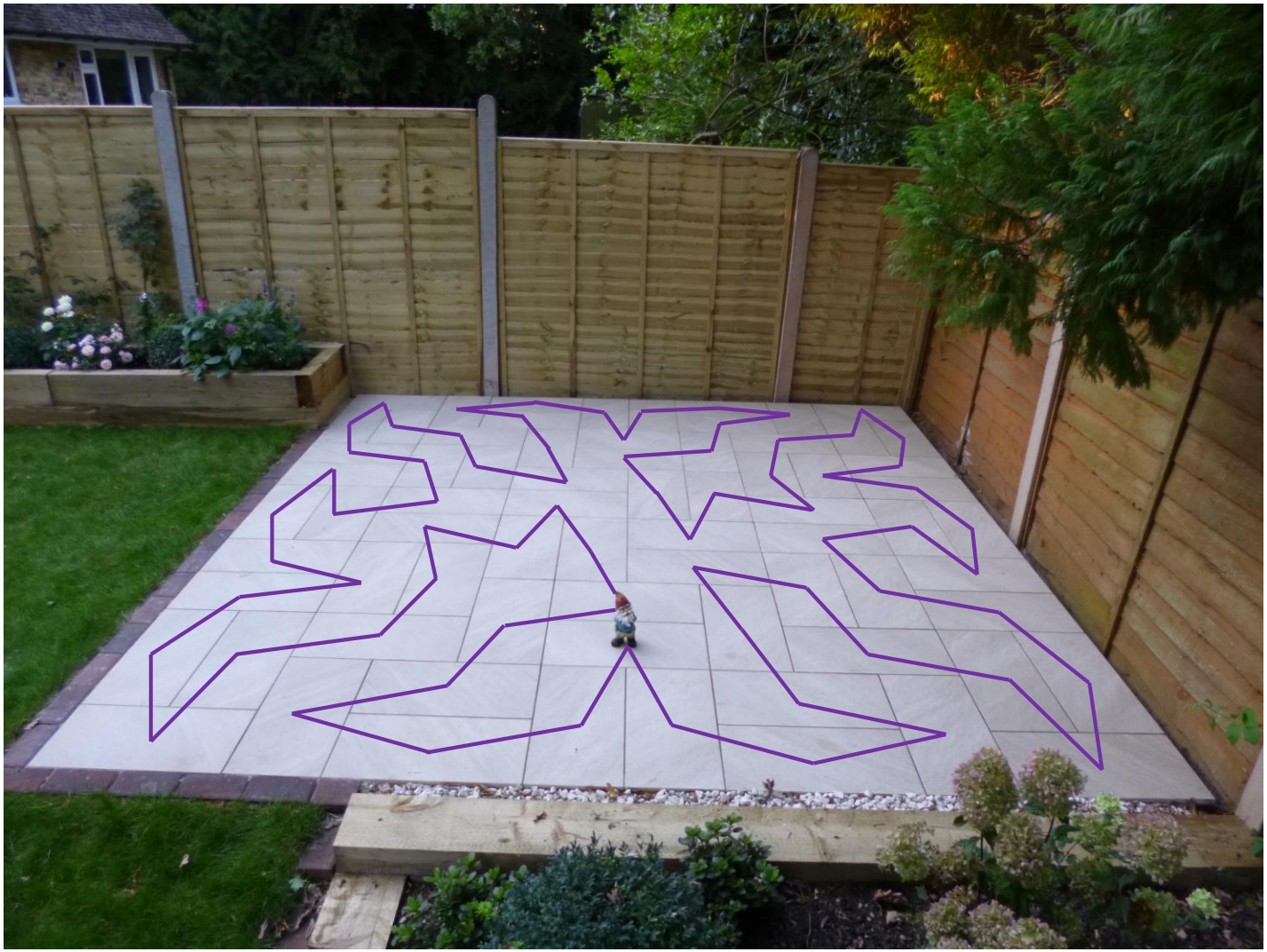